Year 1 Worksheet 8: Australian coins

Question 1: Name the Australian coins.

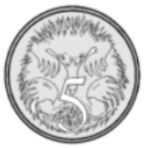	
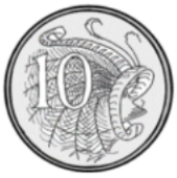	
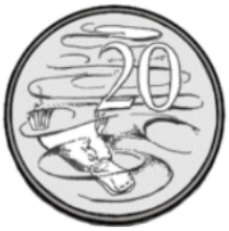	
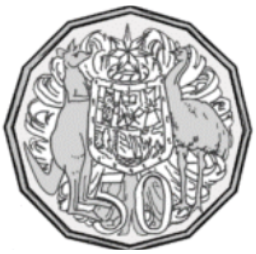	
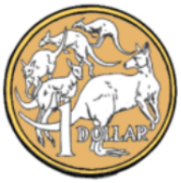	
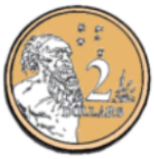	

Question 2:

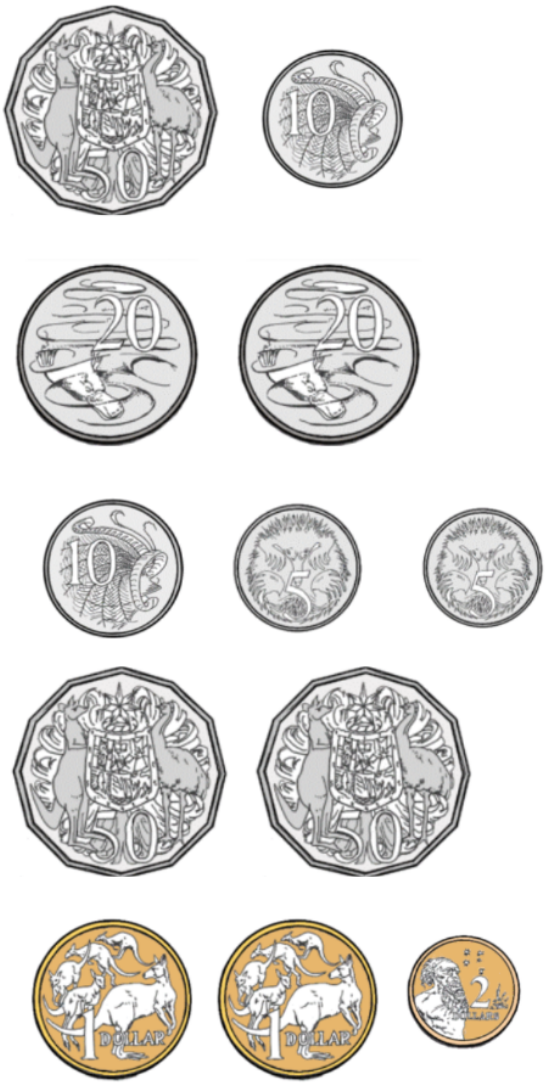

Draw a line to match each coin with its value.

40c

20c

$1

60c

$4

Order from least valuable to most valuable.

Question 3: Write the following in words.

$5.50	five dollars and fifty cents.
$3.10	
$2.75	
$7.20	
$4.05	
$6.30	
$8.15	

Personalised English & Math Tutoring

Redeem Free Assessment

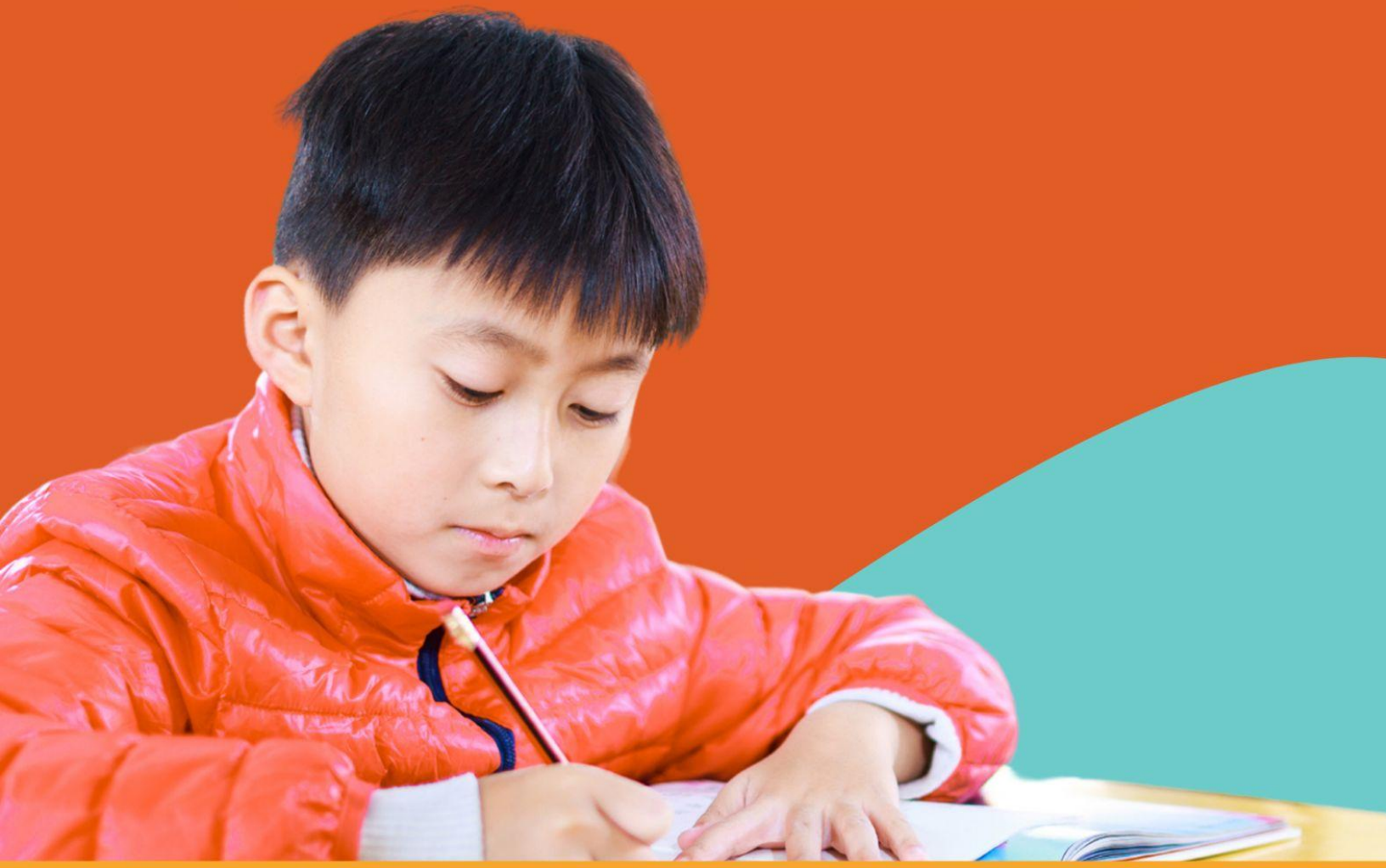

Answer Key

Question 1: Name the Australian coins.

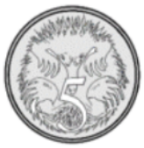	5c
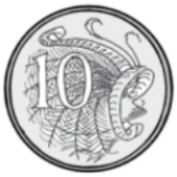	10c
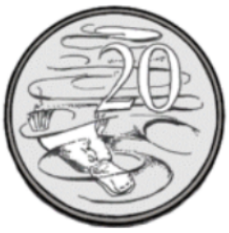	20c
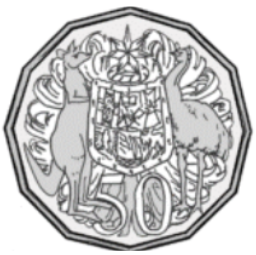	50c
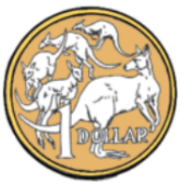	$1
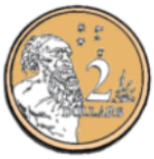	$2

Question 2:

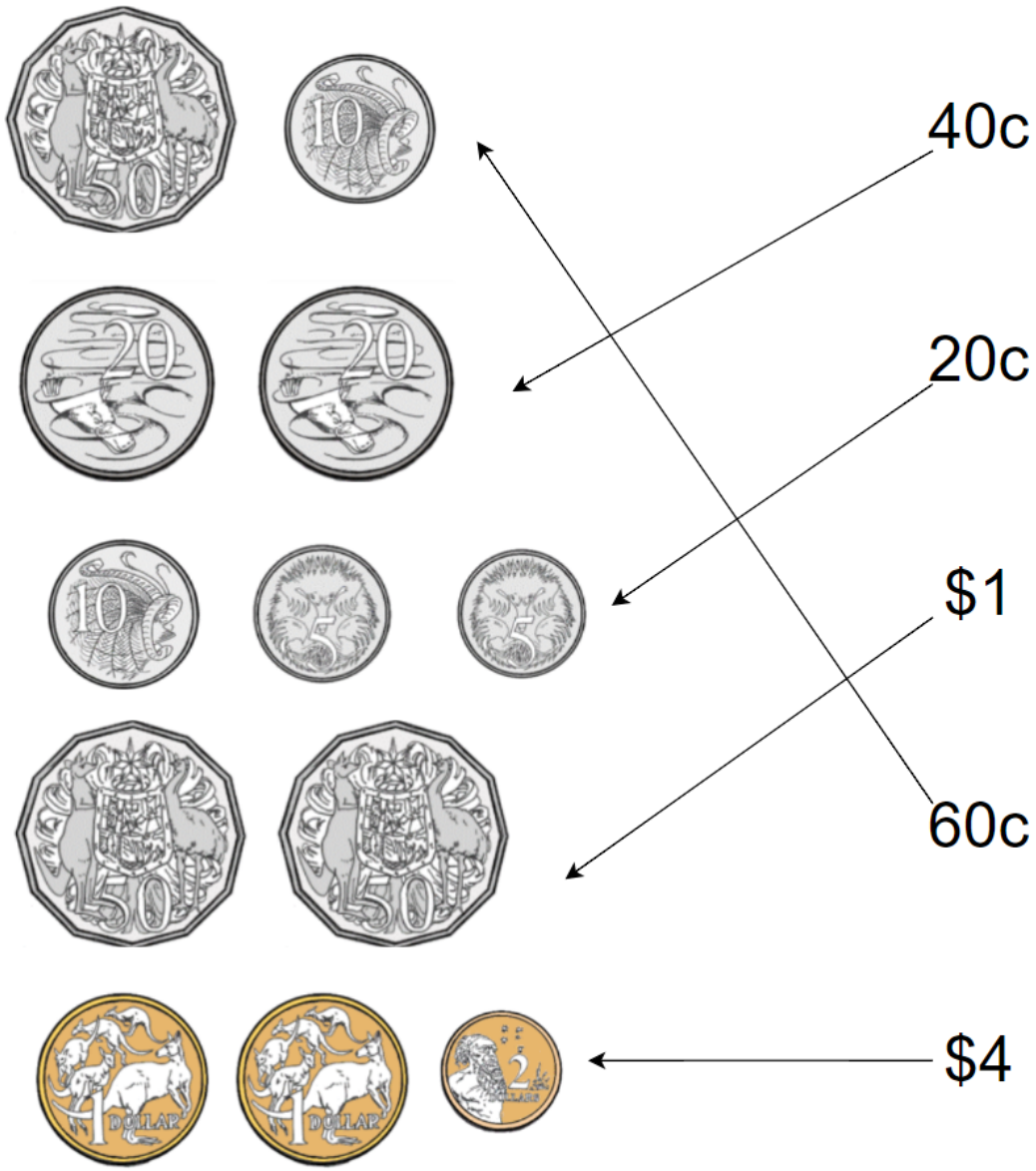

Draw a line to match each coin with its value.

Order from least valuable to most valuable.

$4	$1	60c	40c	20c

Question 3: Write the following in words.

$5.50	five dollars and fifty cents.
$3.10	three dollars and ten cents
$2.75	two dollars and seventy-five cents
$7.20	seven dollars and twenty cents
$4.05	four dollars and five cents
$6.30	six dollars and thirty cents
$8.15	eight dollars and fifteen cents